Name: _____

Name: _____

Area & Perimeter of Irregular Shapes

A/ Find the Area and Perimeter of the following shapes. Show your work.

	Area	Perimeter
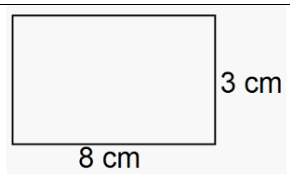 b = h =		
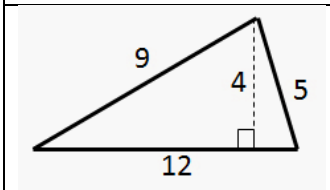 b = h =		
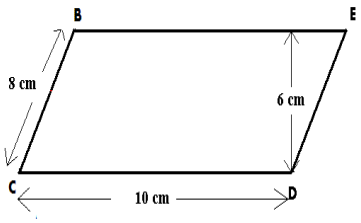 b = h =		
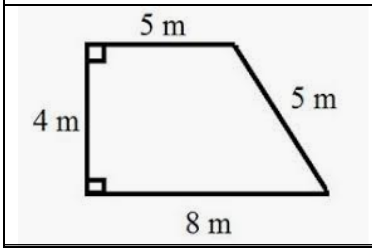		

Name: _____

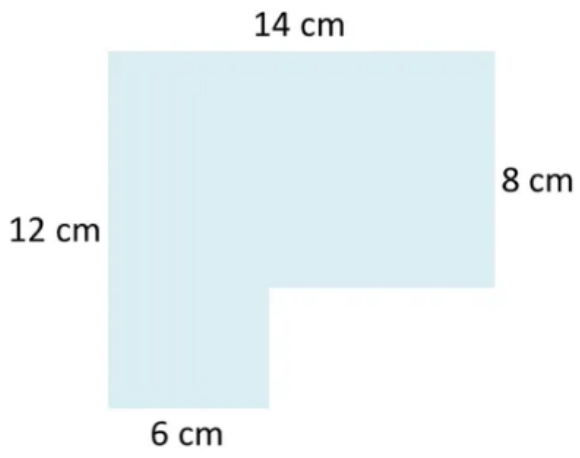

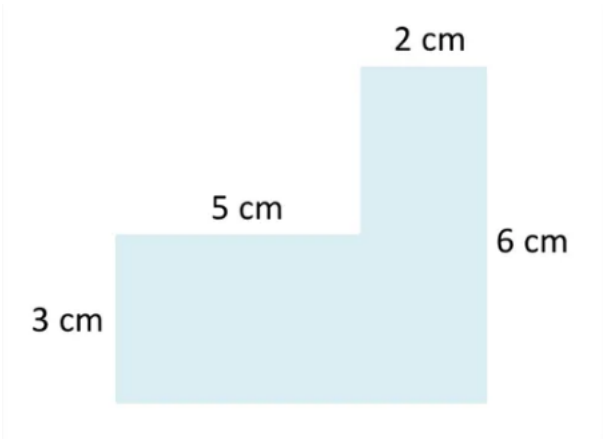

B/ Find the Area and Perimeter of the following shapes. Show your work.

Name: _____

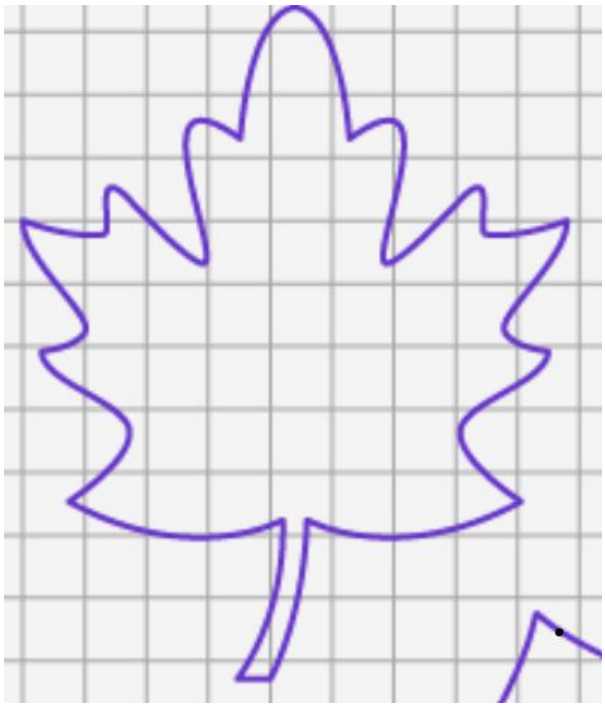

C/ Find the area of the irregular shapes.